Class of Structure of Dynamics

Faculty of Engineering «Department of Civil Engineering»

Prof. A. Gholizad

Email: gholizad@uma.ac.ir

Homework #4 (Total Points 100/100)

$\alpha_1: 11^{th}\ digit\ of\ your\ student\ ID$

$$\left\{ \begin{array}{l} For\ Example\ if\ your\ student\ ID: \\ 40044404135 \\ \alpha_1: 5 \quad if\ \alpha_1 = 0 \implies \alpha_1 = 1 \end{array} \right\}$$

Note: If the 11th digit of the student number is zero, the number 1 should be used for α_1.

PROBLEM1:

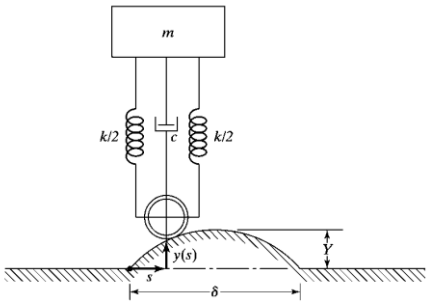

Figure 1-Vehicle traveling on road bump

Figure 1 shows a one degree of freedom model of a motor vehicle traveling in the horizontal direction. Find the relative displacement of the vehicle as it travels over a road bump of the form $y(s) = Y\sin(\pi s/\delta)$.

PROBLEM2:

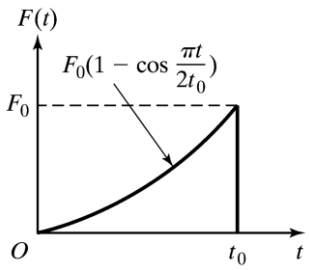

Figure 2- forcing function

Use the Dahamel integral method to derive expressions for the response of an undamped system subjected to the forcing functions shown in Figure 2 .

PROBLEM3:

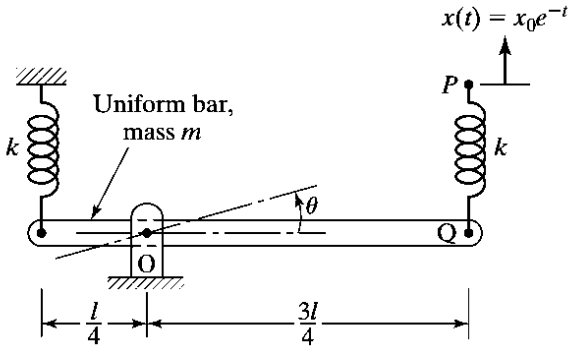

Figure 3-Rigid bar undergoing rotational motion

An automobile once with a passenger and once without a passenger is traveling a rough path with a Find the response of the rigid bar shown in Figure 3 using convolution integral when the end P of the spring PQ is subjected to the displacement, $x(t) = x_0 e^{-\alpha_1 t}$. Data: $k = 500 \times \alpha_1 \frac{N}{m}$, $l = 1 \times \alpha_1\, m$, $m = 10\, kg$, $x_0 = 1 \times \alpha_1\, cm$.

PROBLEM4:

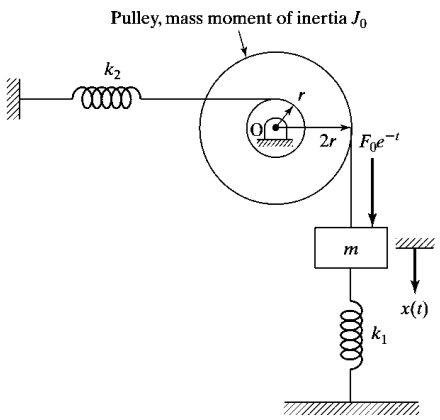

Figure 4-Pulley-mass-spring system subjected to force

Find the response of the mass shown in Figure 4under the force $F(t) = F_0 e^{-\alpha_1 t}$ using convolution integral. Data: $k_1 = 1000 \times \alpha_1 \frac{N}{m}$, $k_1 = 500 \times \alpha_1 \frac{N}{m}$, $r = 6 \times \alpha_1\, m$, $m = 20\, kg$, $J_0 = 1 \times \alpha_1 kg - m^2$ $F_0 = 50 \times \alpha_1\, N$.

Good luck